Reading a dial

Name:	Class:	Date:

Mark	/ 10	%

1)

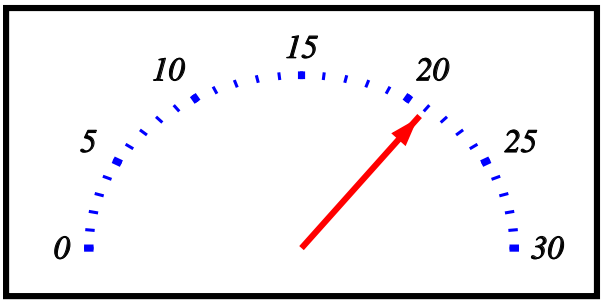

Read the number shown on the scale. [1]

2)

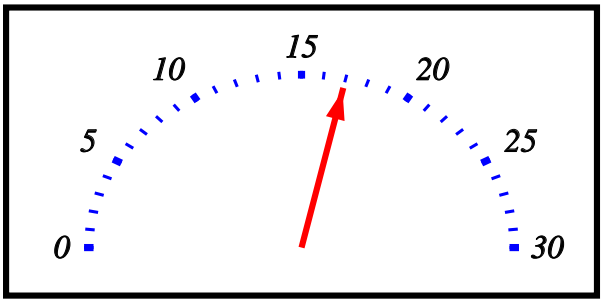

Read the number shown on the scale. [1]

3)

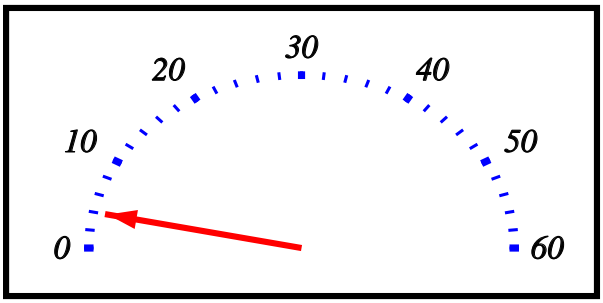

Read the number shown on the scale. [1]

Copyright Mathster.com 2014. Licensed by Your School with permission to redistribute

4)

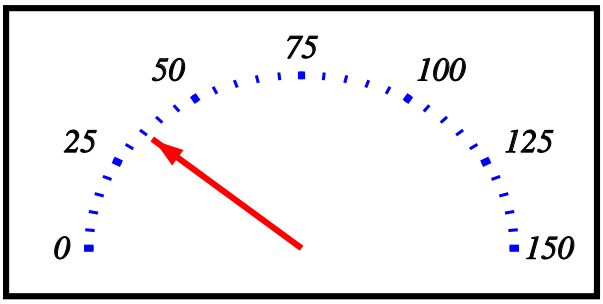

Read the number shown on the scale. [1]

5)

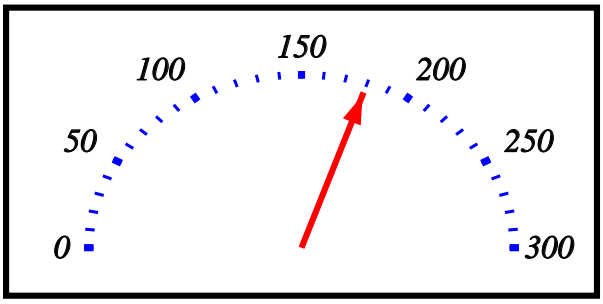

Read the number shown on the scale. [1]

6)

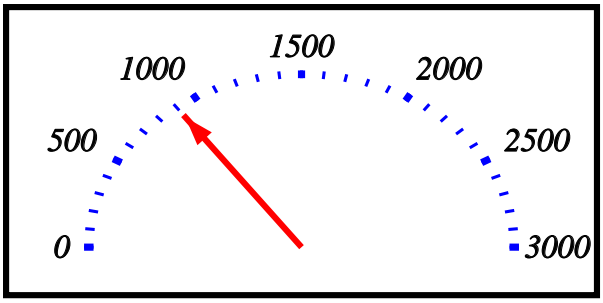

Read the number shown on the scale. [1]

Copyright Mathster.com 2014. Licensed by Your School with permission to redistribute

7)

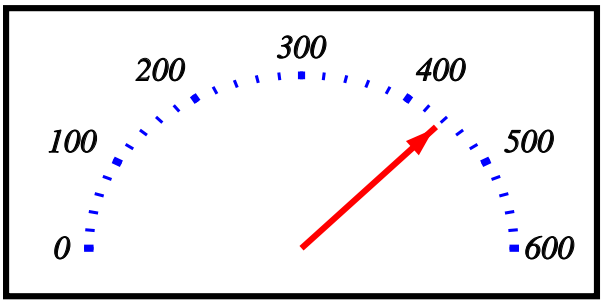

Read the number shown on the scale. [1]

8)

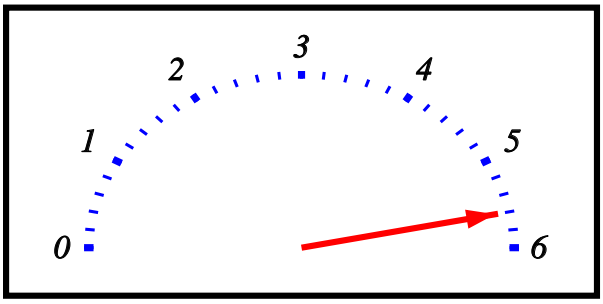

Read the number shown on the scale. [1]

9)

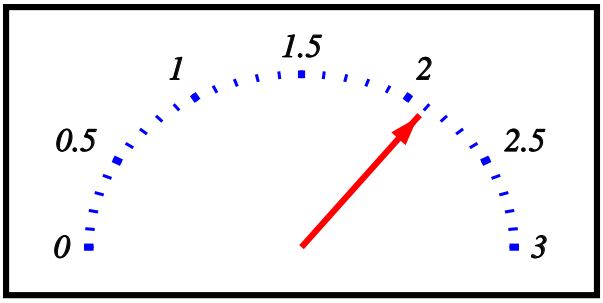

Read the number shown on the scale. [1]

Copyright Mathster.com 2014. Licensed by Your School with permission to redistribute

10)

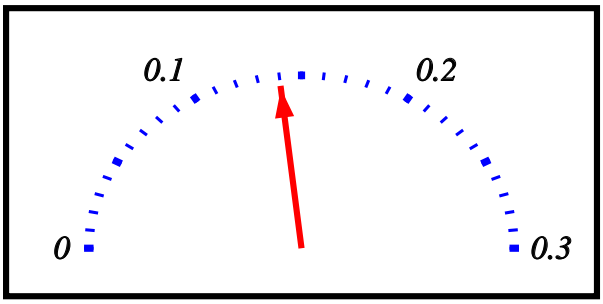

Read the number shown on the scale. [1]

Copyright Mathster.com 2014. Licensed by Your School with permission to redistribute

Solutions for the assessment Reading a dial

1) 21

2) 17

3) 4

4) 35

5) 180

6) 900

7) 440

8) 5.6

9) 2.1

10) 0.14

Copyright Mathster.com 2014. Licensed by Your School with permission to redistribute